Jack Horner

Question 1

Who jumped the furthest?

Children's Long Jump

Name	Distance Jumped
Ruby	355cm
Sienna	284cm
Leo	349cm
Peter	298cm

Question 2

How many goals has Ben scored?

Goals Scored this Season

Name	Goals Scored
Ben	⚽⚽⚽⚽⚽⚽⚽◐
Lucas	⚽⚽⚽⚽⚽
Ali	⚽⚽⚽⚽⚽◐
Max	⚽⚽⚽⚽⚽⚽⚽⚽
George	⚽⚽⚽⚽⚽⚽◐

⚽ = 2 goals

Question 3

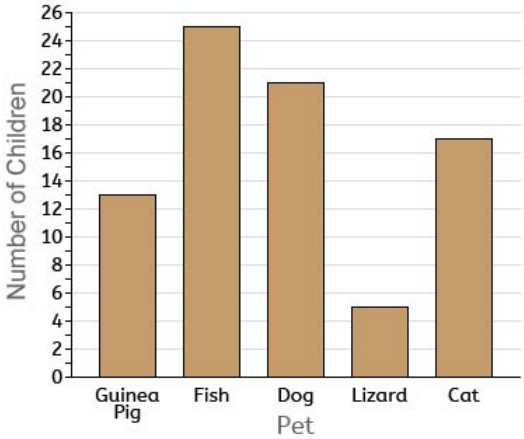

Which pet do 21 children have?

Question 4

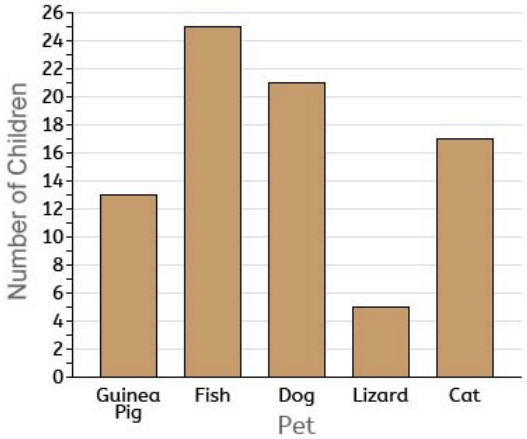

How many children have cats?

Question 5

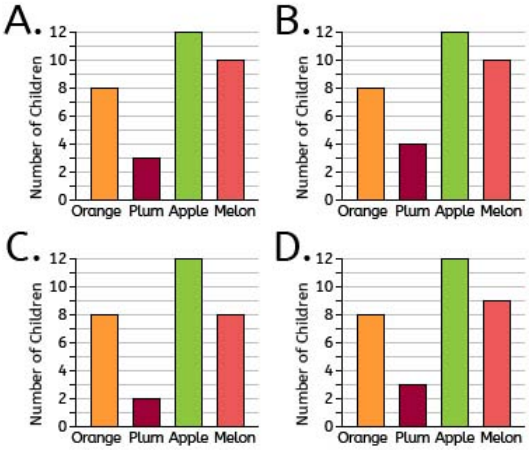

For their favourite fruit, 8 children chose oranges, 3 chose plums, 12 chose apples and 9 chose melons.
Which bar chart correctly shows this data?

Question 6

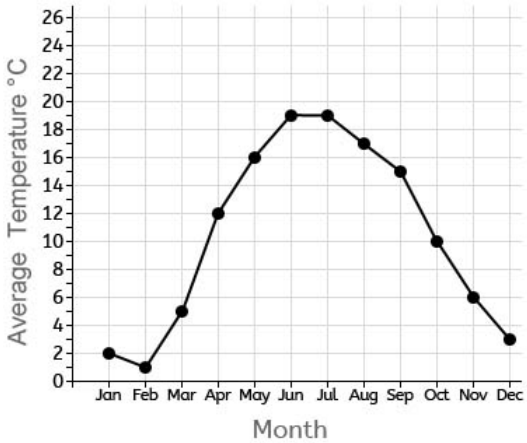

Which month had an average temperature of 10 degrees?

Jack Horner

Question 7

How many cities are cooler than Vienna?

City Temperatures

City	Temperature
Athens	34°C
Brussels	24°C
Dublin	19°C
Geneva	27°C
London	20°C
Moscow	25°C
Oslo	18°C
Vienna	31°C

Question 8

How many goals has the team scored so far this season?

Abbey Colts - Goals this Season

Name	Goals Scored
Ben	⚽⚽⚽⚽⚽⚽⚽
Lucas	⚽⚽
Ali	⚽⚽⚽⚽
Max	⚽⚽⚽⚽⚽⚽
George	⚽

⚽ = 2 goals

Question 9

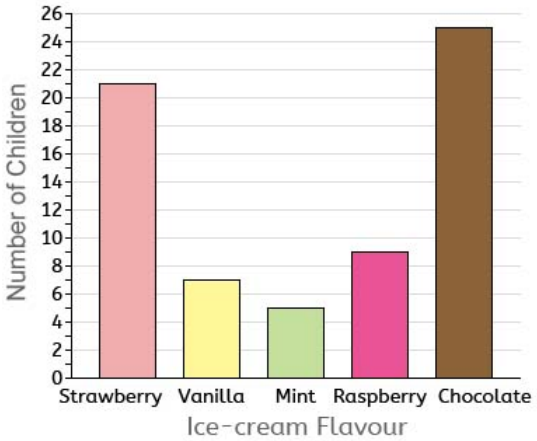

How many more children picked chocolate than mint?

Question 10

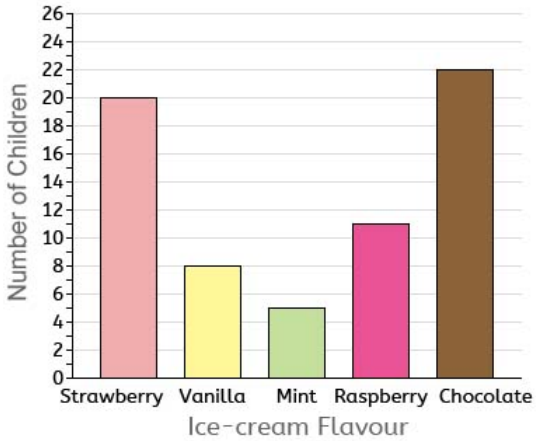

How many children did NOT pick raspberry?

Question 11

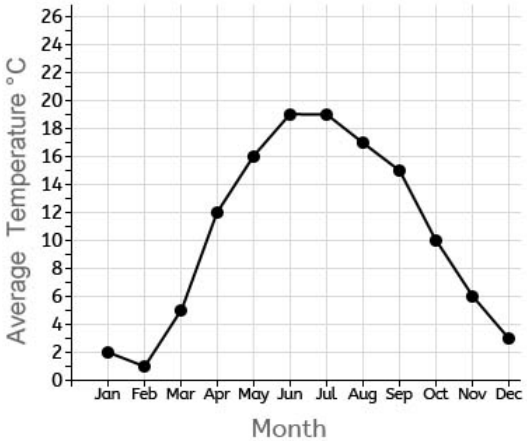

How many degrees different is the average temperature in July to that in October?

Question 12

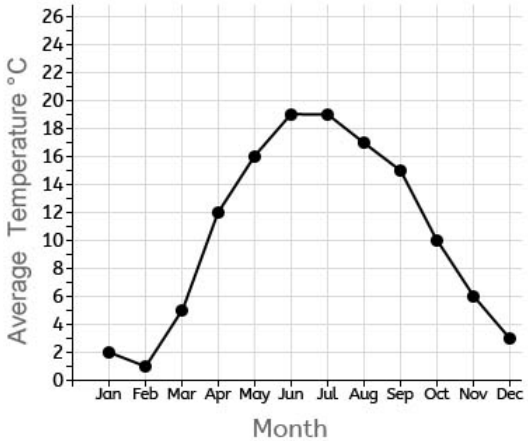

Between which months did the average temperature rise?